9Id/2 Wasted energy 1

9 I d

Name _____ **Class** _____

Some of the answers to these questions are shown jumbled up in brackets at the end of the question.

1 What kind of energy does food supply? _____ (calichem)

2

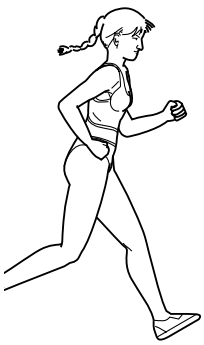

Fill in the missing words on this energy flow diagram:

Chemical energy from _____

USEFUL ENERGY

Kinetic (movement) energy _____%

_____ ENERGY

Heat _____ 75%

3 A light bulb changes _____ energy into _____ and _____ energy.

(eerltailcc, taeh, ghtli)

The _____ energy is useful energy, and the heat energy is _____ energy. (tglih, sedwat)

4

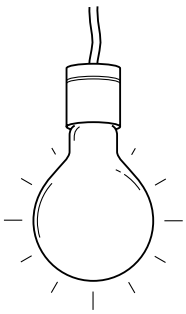

Fill in the missing words on this energy flow diagram:

_____ energy

_____ ENERGY

Light _____ 15%

_____ ENERGY

_____ energy _____%

5 What force causes a car engine to get hot? _____ (noitfric)

6 A car wastes 75% of its energy. How efficient is it? _____

S knowledge, literacy

© Pearson Education Limited 2002